Reading Coordinate Planes

Name:

Determine which coordinate plane answers each question.

A.

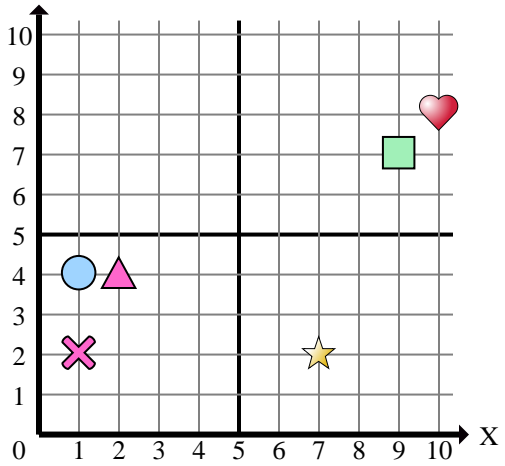

B.

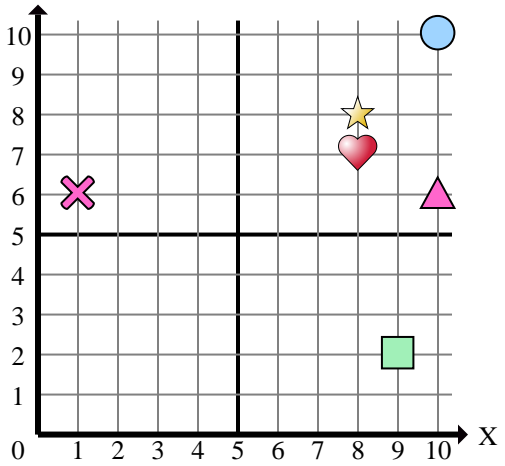

C.

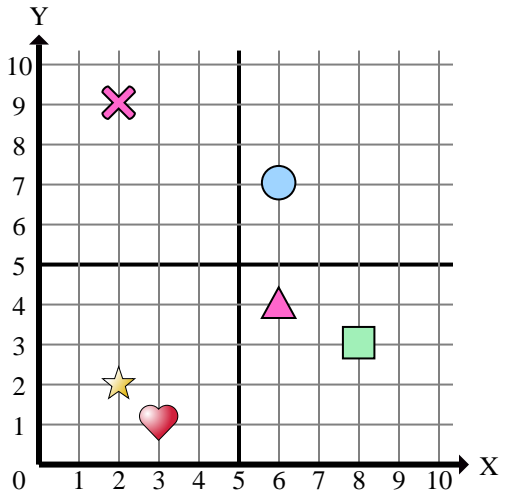

D.

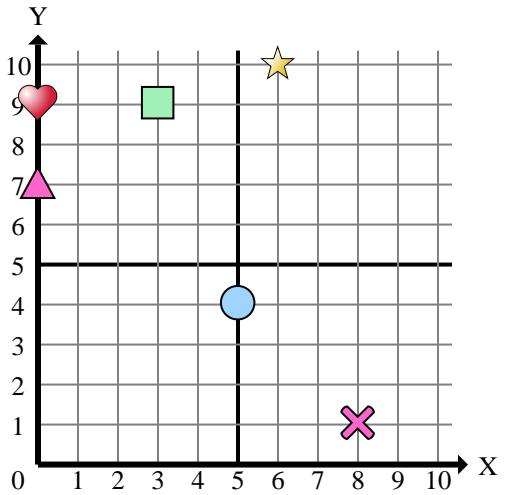

1) Which coordinate plane has a shape at (8 , 8)?

2) Which coordinate plane has a shape at (1 , 4)?

3) Which coordinate plane has a shape at (5 , 4)?

4) Which coordinate plane has a shape at (8 , 7)?

5) Which coordinate plane has a shape at (0 , 9)?

6) Which coordinate plane has a shape at (2 , 9)?

7) Which coordinate plane has a shape at (6 , 4)?

8) Which coordinate plane has a shape at (3 , 1)?

9) Which coordinate plane has a shape at (10 , 6)?

10) Which coordinate plane has a shape at (6 , 10)?

11) Which coordinate plane has a shape at (7 , 2)?

12) Which coordinate plane has a shape at (8 , 3)?

13) Which coordinate plane has a shape at (9 , 2)?

14) Which coordinate plane has a shape at (9 , 7)?

15) Which coordinate plane has a shape at (8 , 1)?

Answers

1. _____
2. _____
3. _____
4. _____
5. _____
6. _____
7. _____
8. _____
9. _____
10. _____
11. _____
12. _____
13. _____
14. _____
15. _____

1-10	93	87	80	73	67	60	53	47	40	33
11-15	27	20	13	7	0					

Reading Coordinate Planes

Name: **Answer Key**

Determine which coordinate plane answers each question.

A.

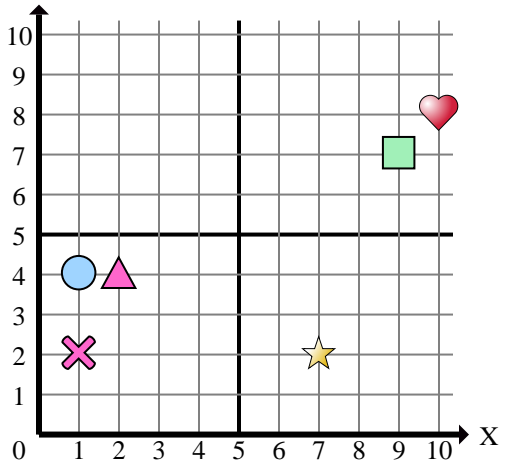

B.

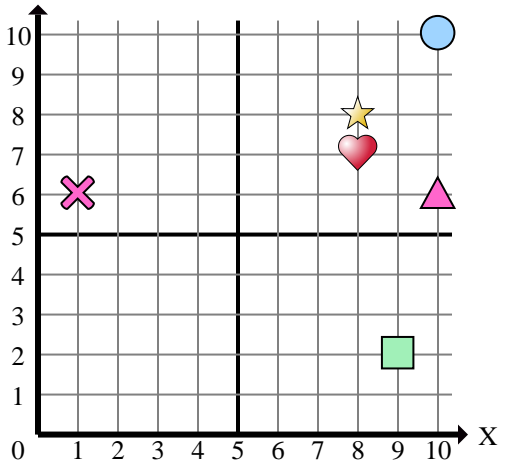

C.

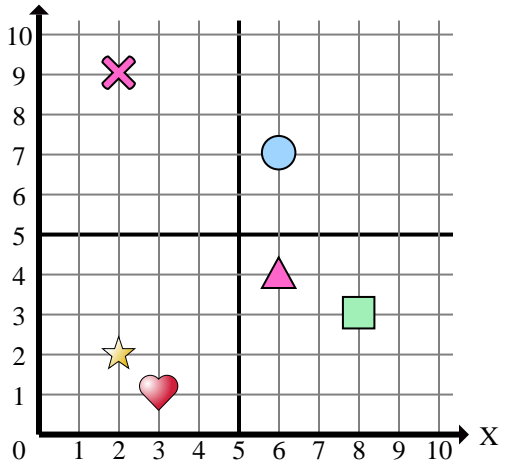

D.

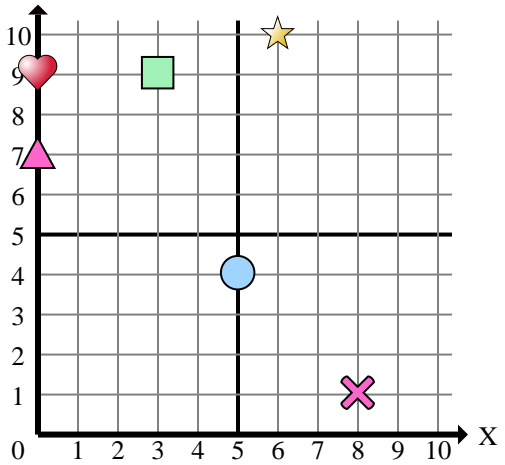

1) Which coordinate plane has a shape at (8 , 8)?

2) Which coordinate plane has a shape at (1 , 4)?

3) Which coordinate plane has a shape at (5 , 4)?

4) Which coordinate plane has a shape at (8 , 7)?

5) Which coordinate plane has a shape at (0 , 9)?

6) Which coordinate plane has a shape at (2 , 9)?

7) Which coordinate plane has a shape at (6 , 4)?

8) Which coordinate plane has a shape at (3 , 1)?

9) Which coordinate plane has a shape at (10 , 6)?

10) Which coordinate plane has a shape at (6 , 10)?

11) Which coordinate plane has a shape at (7 , 2)?

12) Which coordinate plane has a shape at (8 , 3)?

13) Which coordinate plane has a shape at (9 , 2)?

14) Which coordinate plane has a shape at (9 , 7)?

15) Which coordinate plane has a shape at (8 , 1)?

Answers

1. B
2. A
3. D
4. B
5. D
6. C
7. C
8. C
9. B
10. D
11. A
12. C
13. B
14. A
15. D

1-10	93	87	80	73	67	60	53	47	40	33
11-15	27	20	13	7	0					

Reading Coordinate Planes

Name:

Determine which coordinate plane answers each question.

1) Which coordinate plane has a star at (8 , 8)?

2) Which coordinate plane has a circle at (1 , 4)?

3) Which coordinate plane has a circle at (5 , 4)?

4) Which coordinate plane has a heart at (8 , 7)?

5) Which coordinate plane has a heart at (0 , 9)?

6) Which coordinate plane has a cross at (2 , 9)?

7) Which coordinate plane has a triangle at (6 , 4)?

8) Which coordinate plane has a heart at (3 , 1)?

9) Which coordinate plane has a triangle at (10 , 6)?

10) Which coordinate plane has a star at (6 , 10)?

Answers

1. _____
2. _____
3. _____
4. _____
5. _____
6. _____
7. _____
8. _____
9. _____
10. _____

1-10	90	80	70	60	50	40	30	20	10	0